Nama _____ Tanggal _____

Hitung & Pasangkan

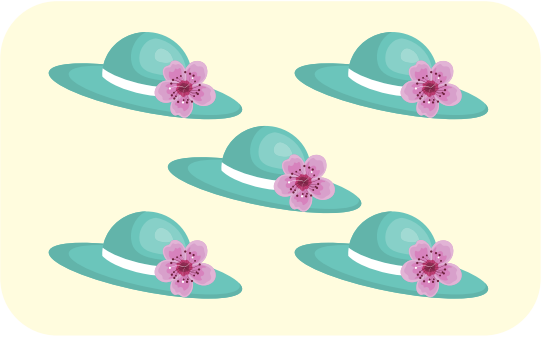

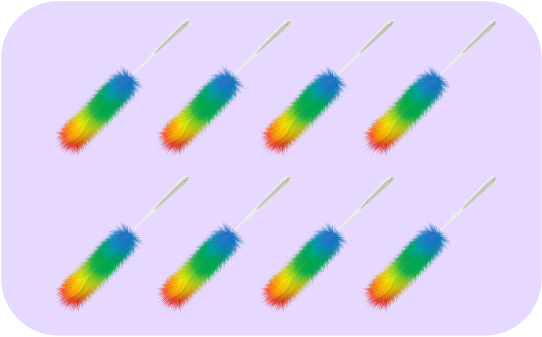

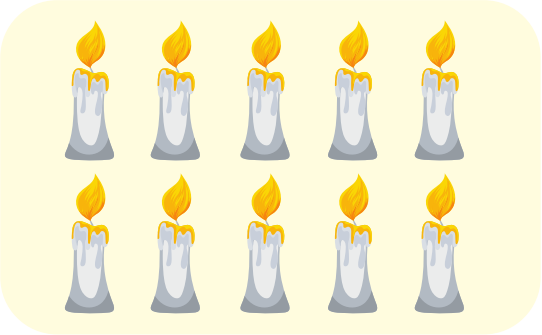

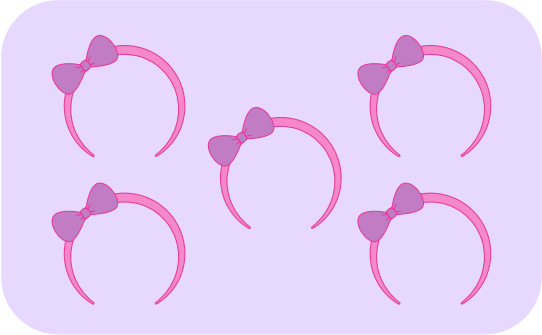

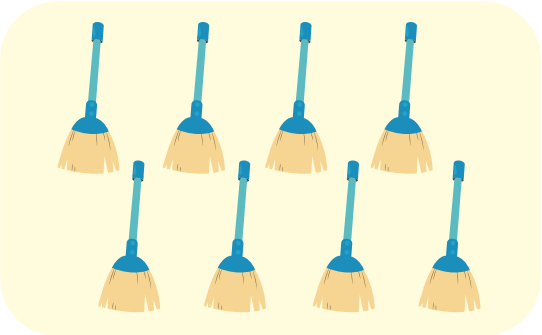

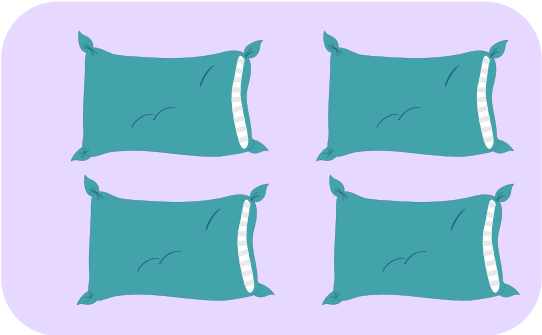

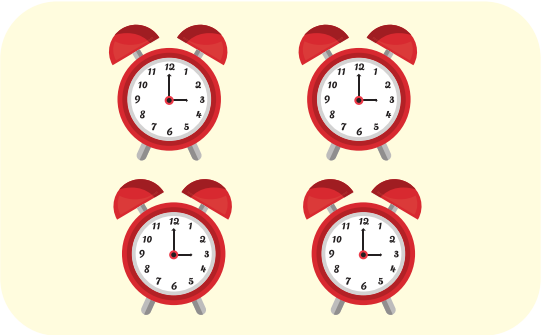

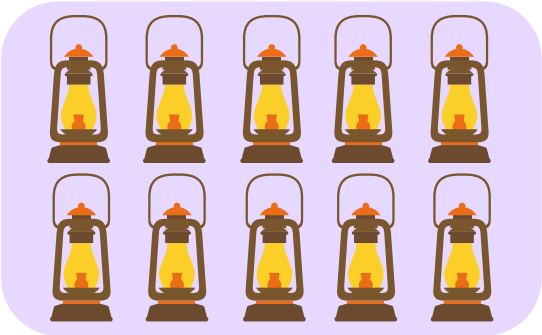

Pasangkan kelompok benda yang jumlahnya sama!

LembarKerja.com
Bringing The Learning Resources to Your Hand

©2021 LembarKerja.Com
For more worksheets, please visit: https://lembarkerja.com/

Nama _____ Tanggal _____

Hitung & Pasangkan

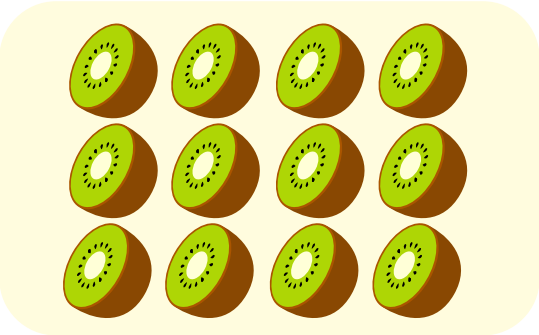

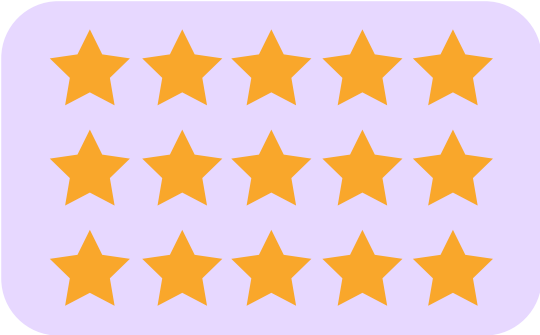

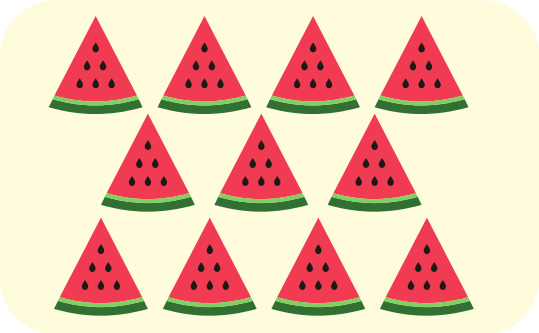

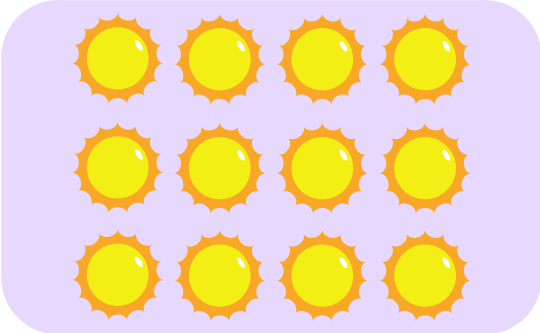

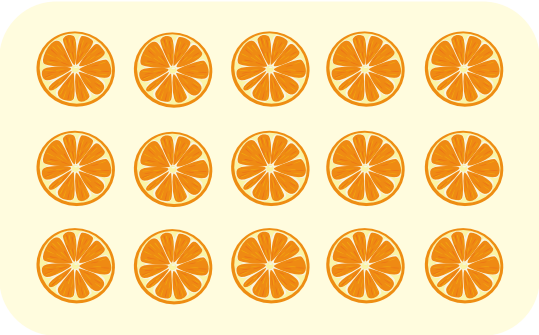

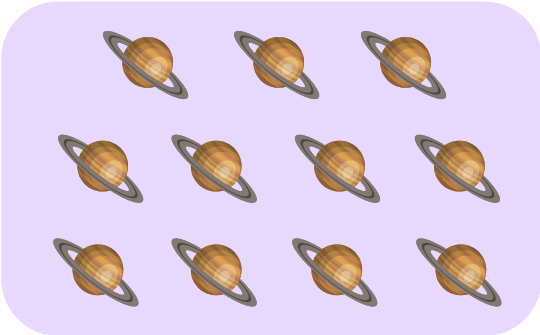

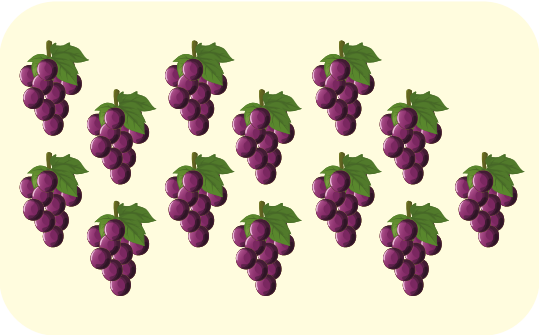

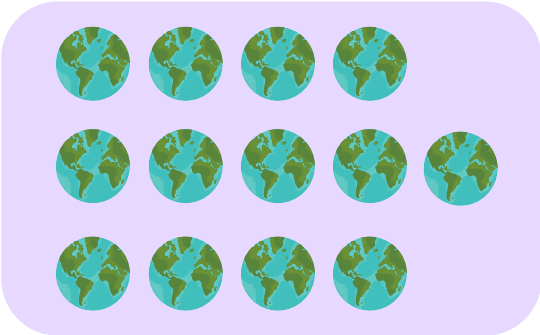

Pasangkan kelompok benda yang jumlahnya sama!

LembarKerja.com
Bringing The Learning Resources to Your Hand

©2021 LembarKerja.Com
For more worksheets, please visit: https://lembarkerja.com/