Lembar Kerja

Berhitung

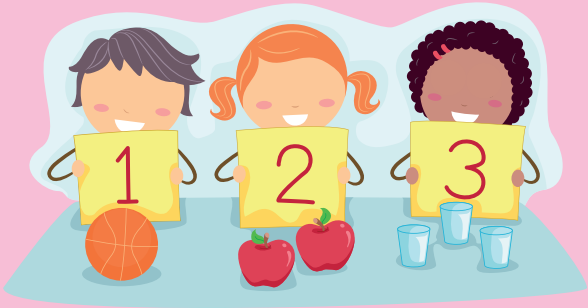

Hitung setiap kaki binatang dalam kotak dan silanglah jumlah yang benar

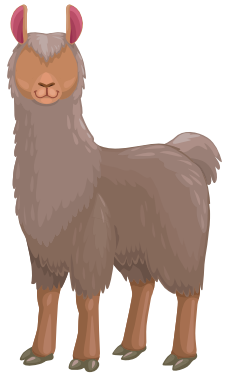

2 4 6

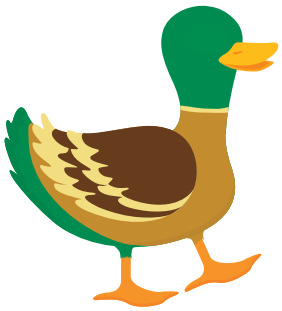

8 4 2

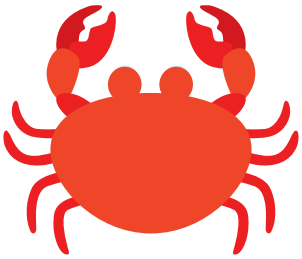

10 8 6

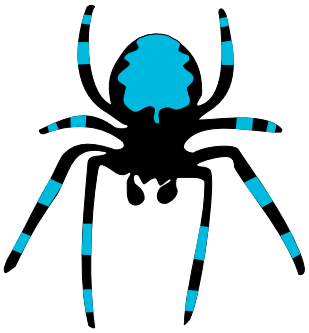

8 6 4

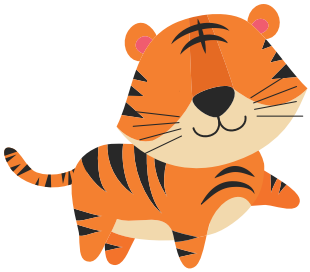

2 3 4

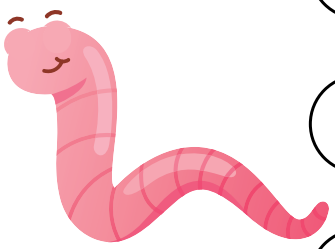

0 1 2

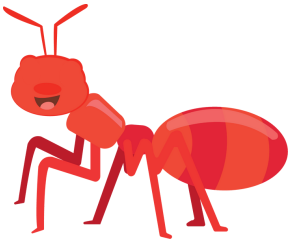

6 4 2

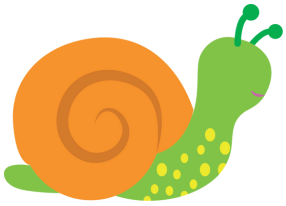

1 0 2

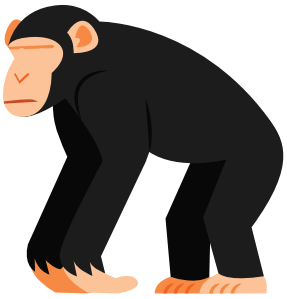

4 3 2

©2022 LembarKerja.Com
For more worksheets, please visit: https://lembarkerja.com/

LembarKerja.com
Bringing The Learning Resources to Your Hand