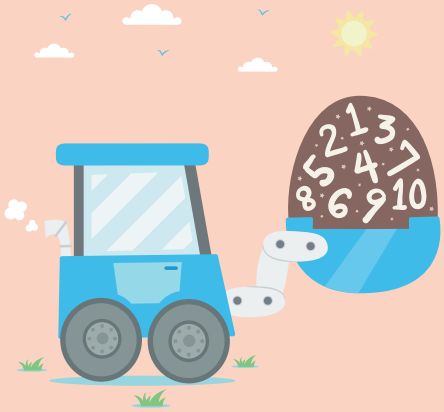

Lembar Kerja

Berhitung

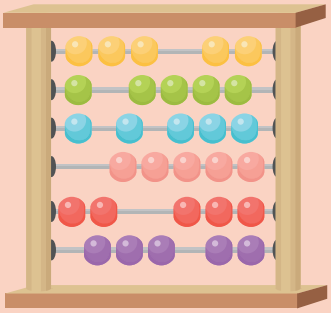

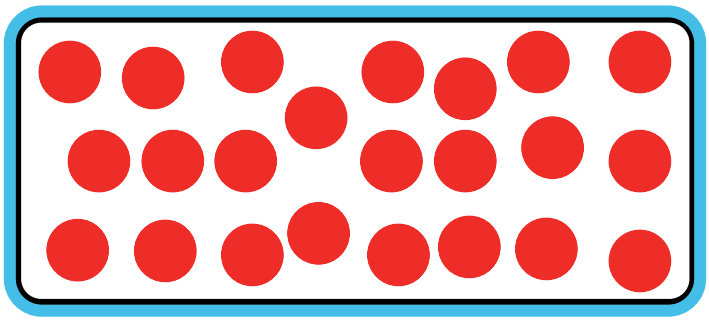

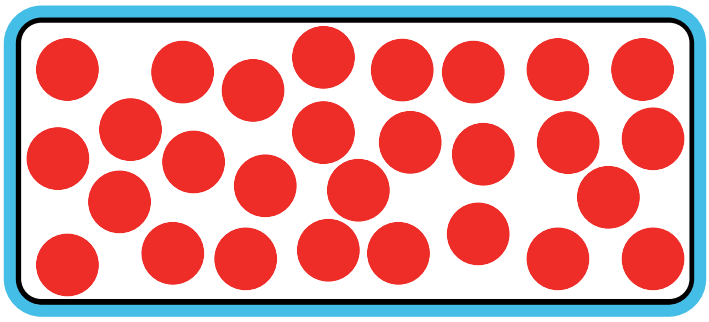

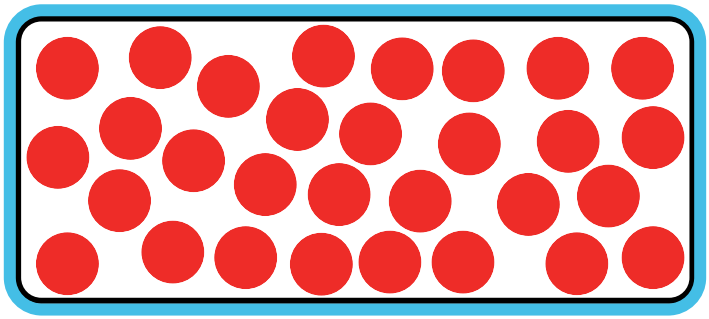

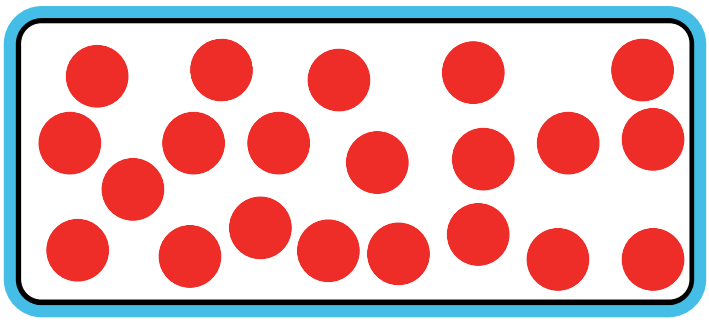

Hitunglah jumlah titik merah dalam setiap kotak, kemudian tariklah garis ke angka yang benar!

21

23

28

30

©2025 LembarKerja.Com
For more worksheets, please visit: https://lembarkerja.com/

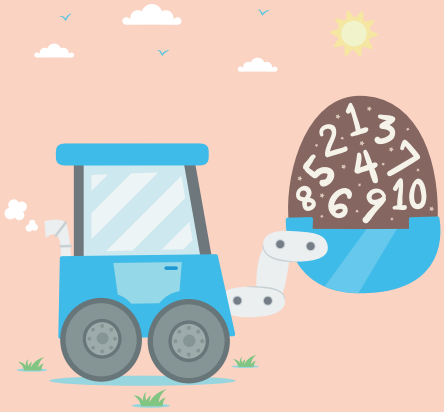

Lembar Kerja

Berhitung

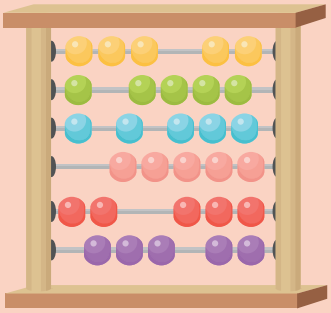

Hitunglah jumlah titik merah dalam setiap kotak, kemudian tariklah garis ke angka yang benar!

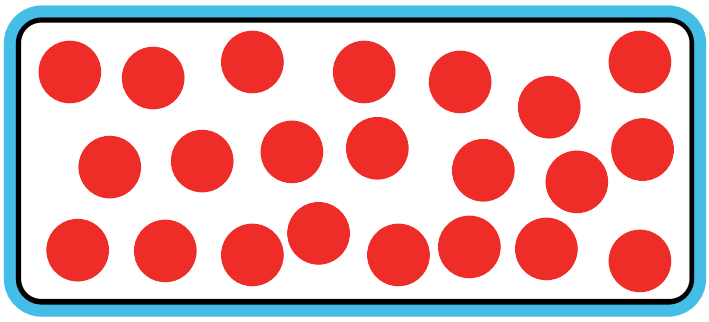

22

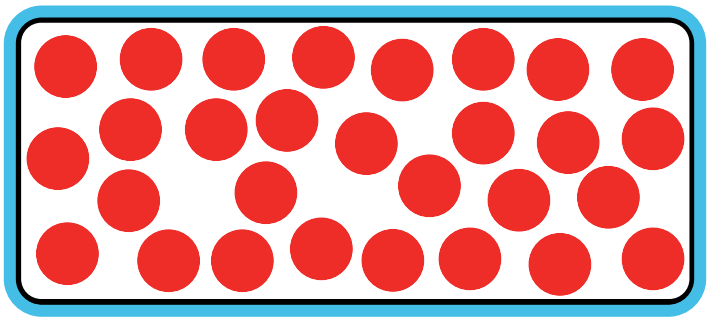

25

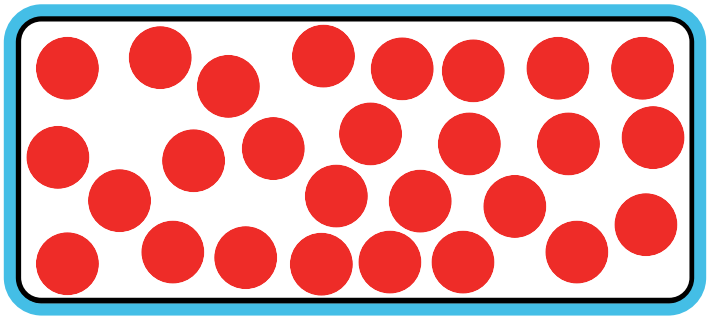

27

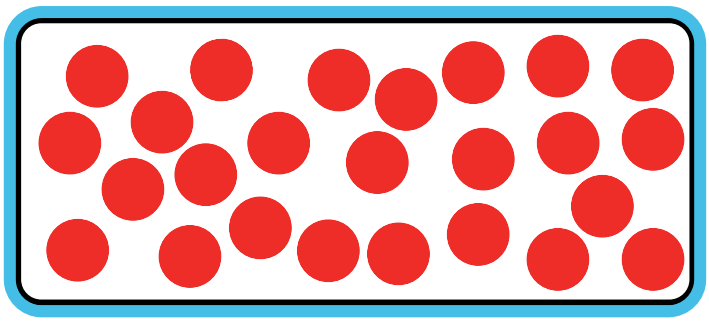

29

LembarKerja.com
Bringing The Learning Resources to Your Hand

©2025 LembarKerja.Com
For more worksheets, please visit: https://lembarkerja.com/